Pick 'n' Mix

I can estimate the number of objects in a group then count to check.

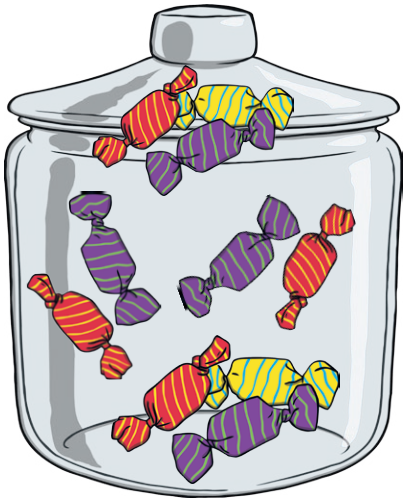

Estimate _____

Check _____

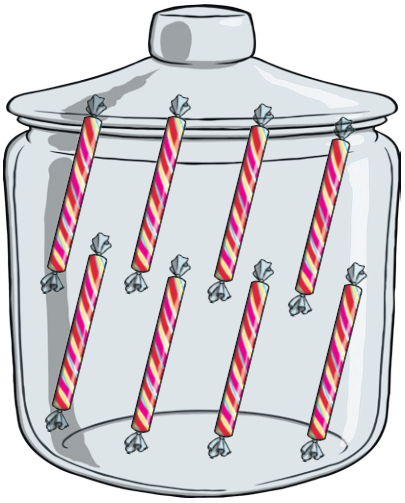

Estimate _____

Check _____

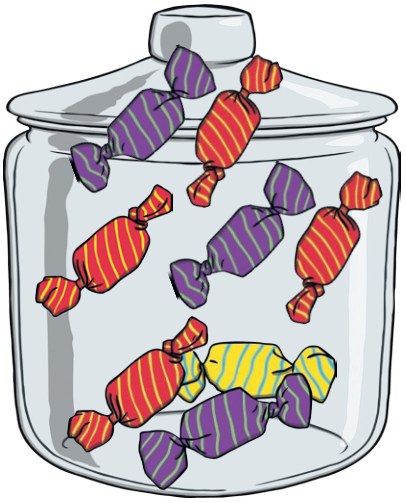

Estimate _____

Check _____

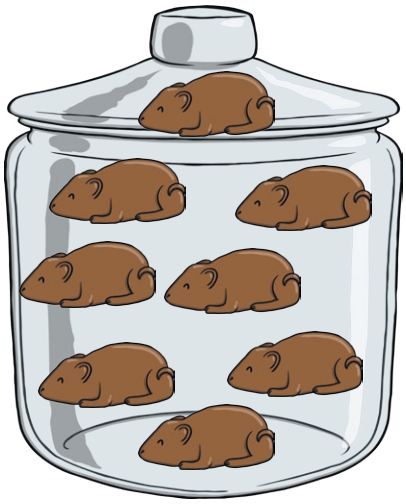

Estimate _____

Check _____

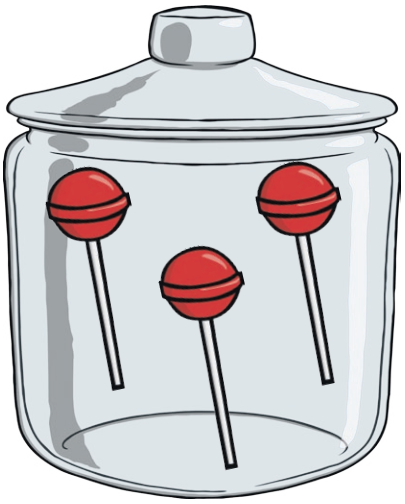

Estimate _____

Check _____

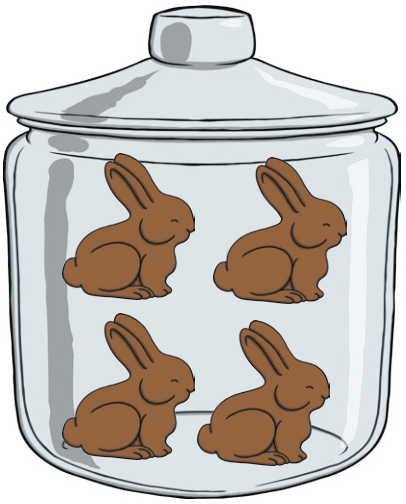

Estimate _____

Check _____

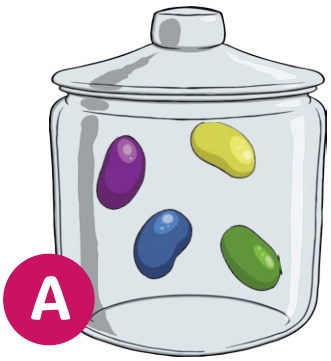

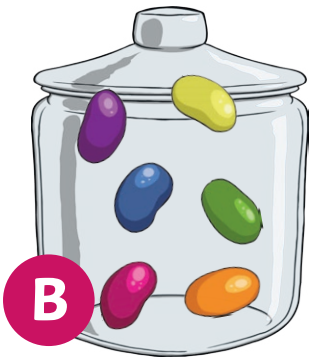

Which has more? Estimate then check.

Estimate _____

Check _____

Pick 'n' Mix

I can estimate the number of objects in a group then count to check.

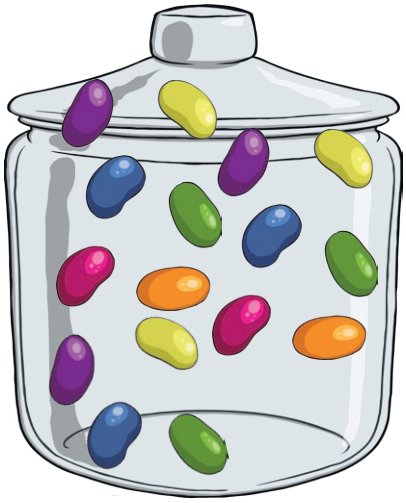

Estimate _____

Check _____

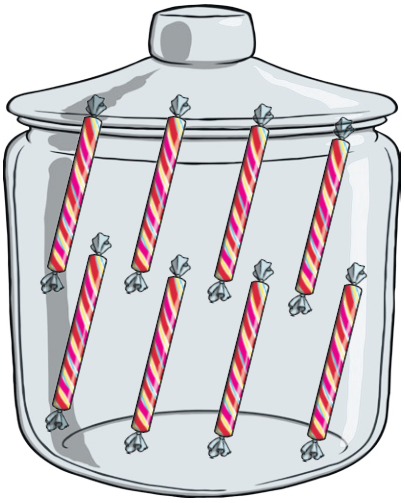

Estimate _____

Check _____

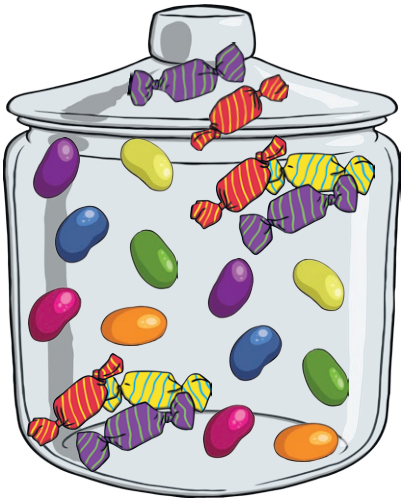

Estimate _____

Check _____

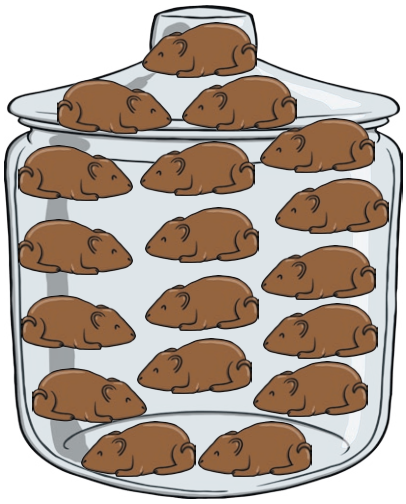

Estimate _____

Check _____

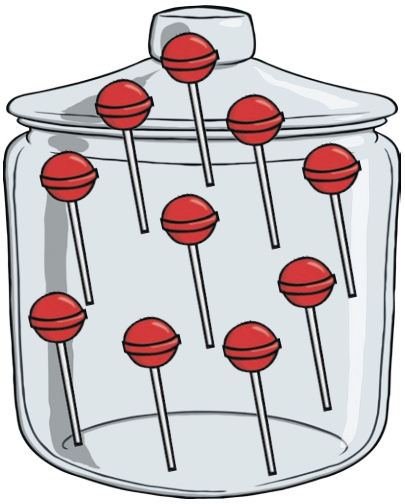

Estimate _____

Check _____

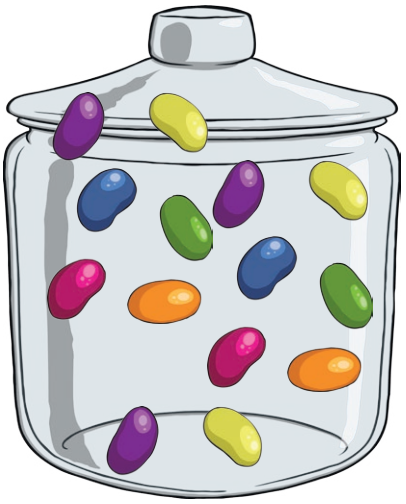

Estimate _____

Check _____

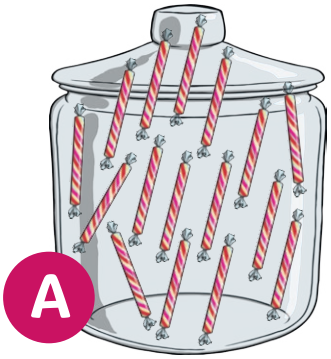

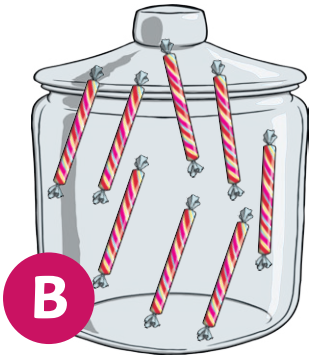

Which has more? Estimate then check.

Estimate _____

Check _____

Pick 'n' Mix

I can estimate and compare amounts, counting to check.

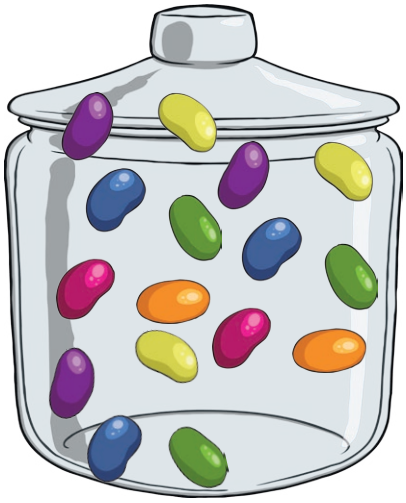

Estimate _____

Check _____

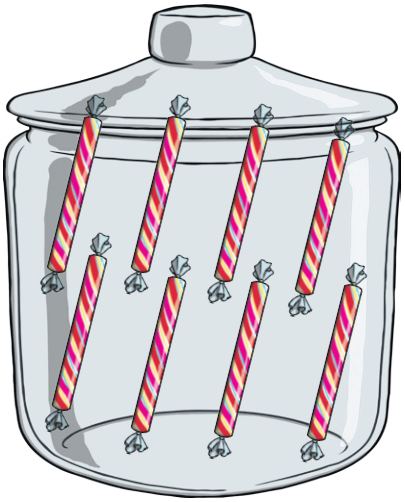

Estimate _____

Check _____

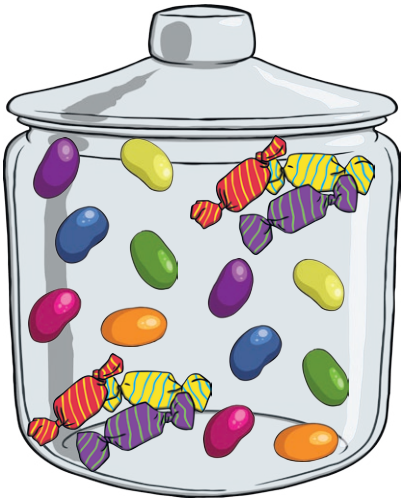

Estimate _____

Check _____

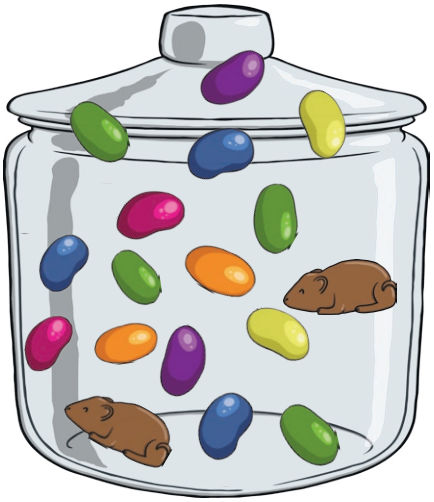

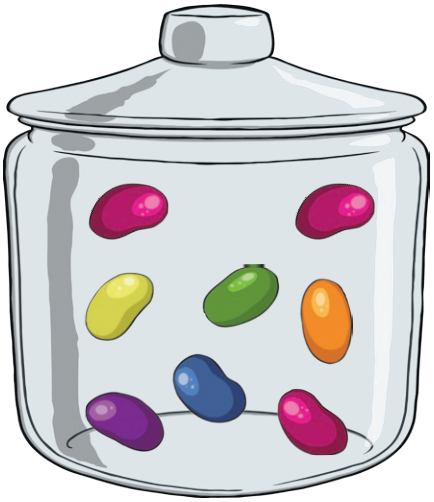

Looking at both jars, estimate which colour of sweet there are the most of.

I think there are mostly_____coloured sweets.

Estimate then count the number of sweets to check.

	Estimate	Check
Green		
Yellow		
Red		
Purple		
Brown		

Challenge

How many cubes will it take to fill a plastic container?

Record your estimation.

My estimation _____. The result _____.